Naming Bones

twinkl

twinkl
Quality Standard
Approved

Aim

- I can identify and name bones.

Success Criteria

- I can identify and name the main bones in the body.
- I can label a human skeleton with the scientific names of bones.
- I can compare and label the skeleton of a human and a different type of animal.

twinkl.co.uk

Name Those Bones!

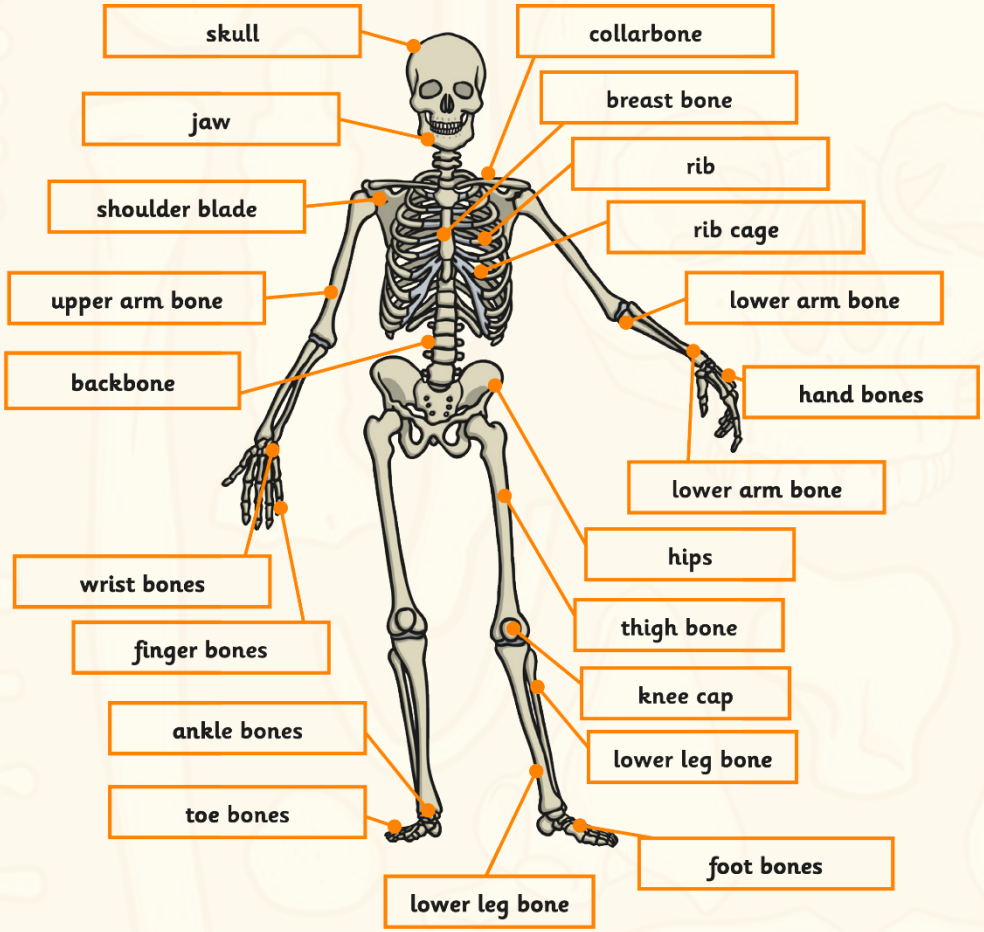

Have another look over the bones in the body.

Today you are going to learn the scientific bones for some of the bones in the body.

twinkl.co.uk

Scientific Names

Whole Class

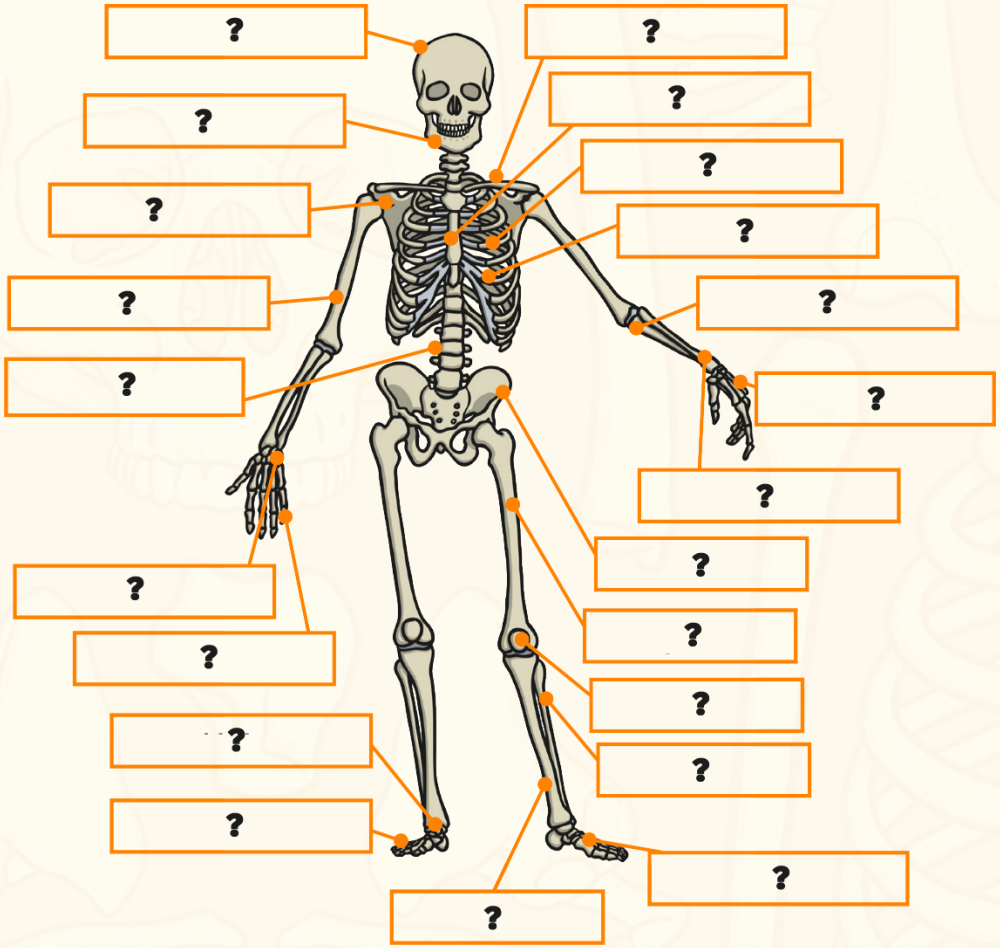

So far you have used the common names we call bones.

Bones are also called by their scientific names.

Do you know any of the scientific names of bones?

twinkl.co.uk

Scientific Names

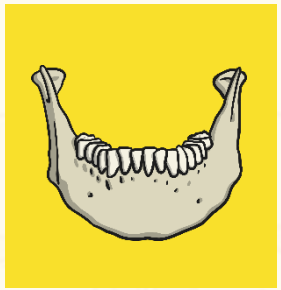

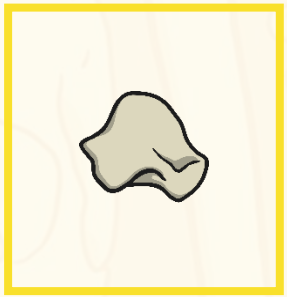

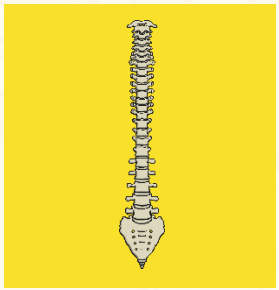

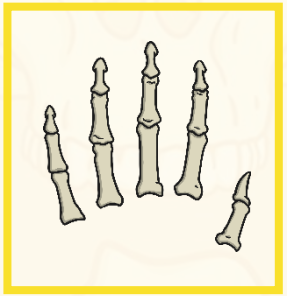

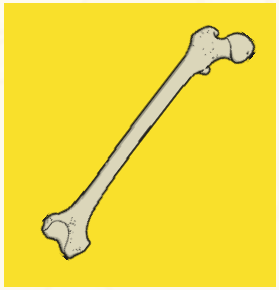

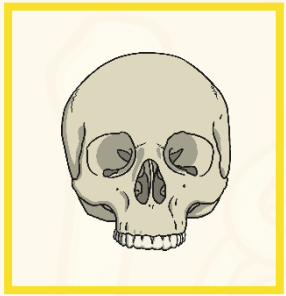

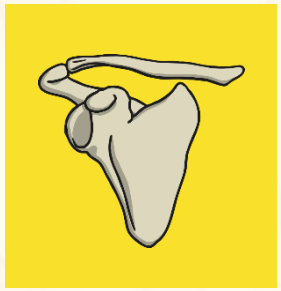

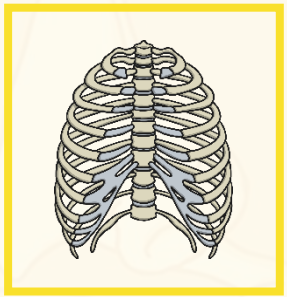

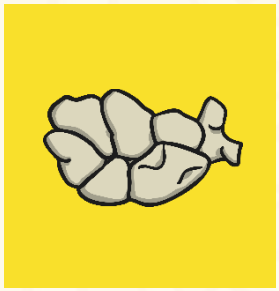

Have a look at the bones in the pictures.
The scientific names are listed below. Can you match the scientific name to the correct picture?

Cranium
Mandible
Vertebral Column
Femur
Carpals
Phalanges
Talus
Thoracic cage
Scapula

Use the word mat on the next slide to check your answers.

twinkl.co.uk

Scientific Bone Names

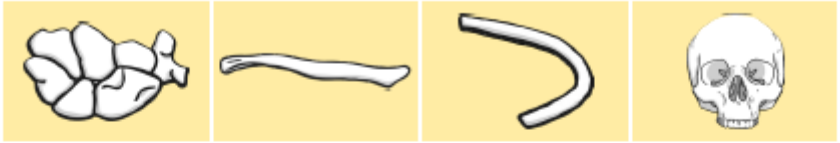

carpals	clavicle	costal	cranium
femur	fibula	humerus	mandible
metacarpals	metatarsals	patella	pelvis
phalanges (hand)	phalanges (feet)	radius	scapula
sternum	talus	thoracic cage	tibia
ulna			vertebral column

twinkl
visit twinkl.com

twinkl.co.uk

Scientific Names

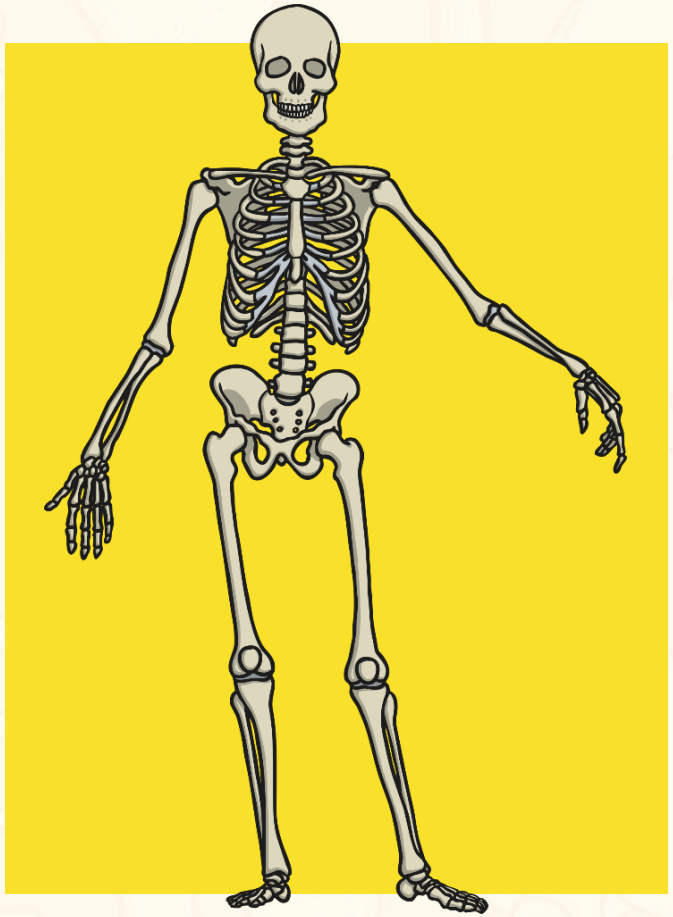

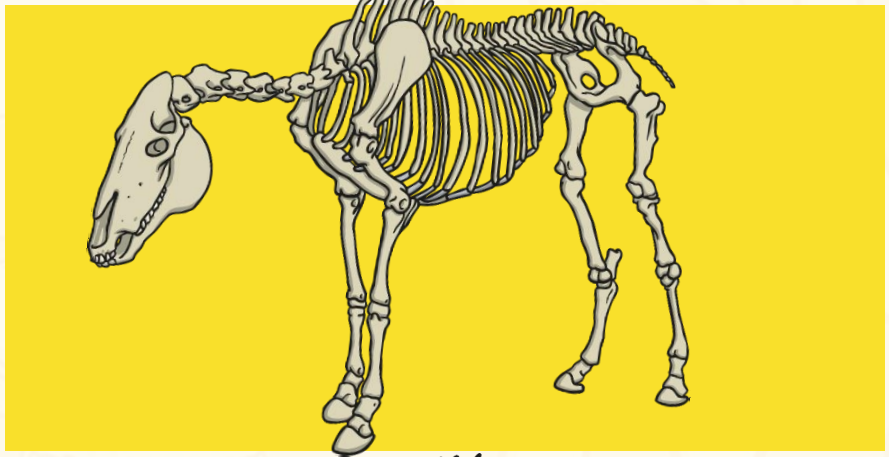

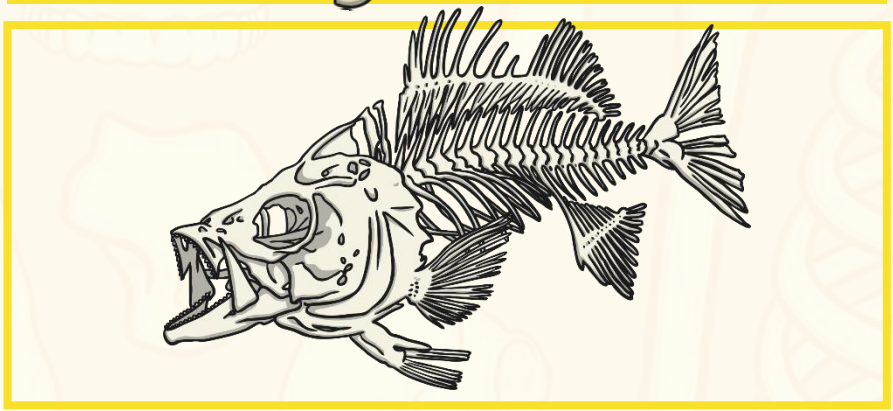

Do all animals have the same types of bones? Do the bones look alike?

twinkl.co.uk

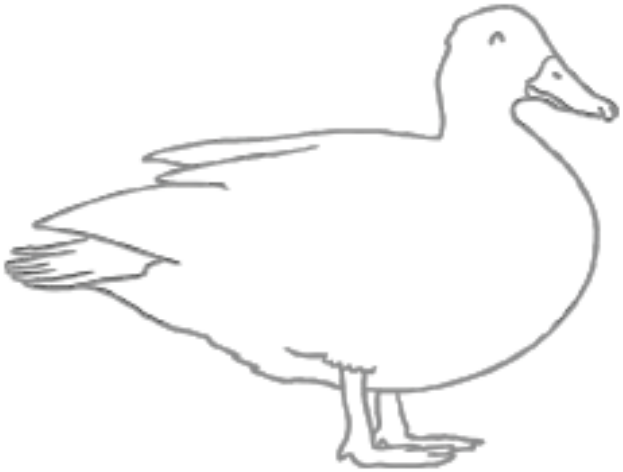

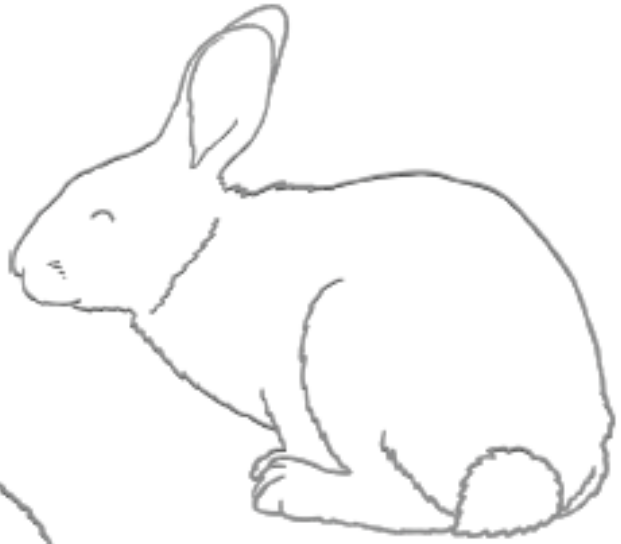

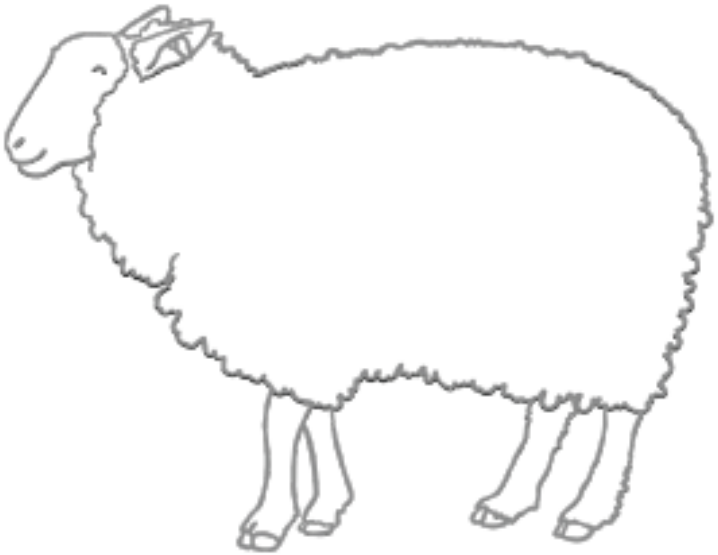

Below are outlines of different animals with endoskeletons. Draw what you think their skeletons look like.

Label the bones with the common names of the bones.

twinkl.co.uk

Fish Bones

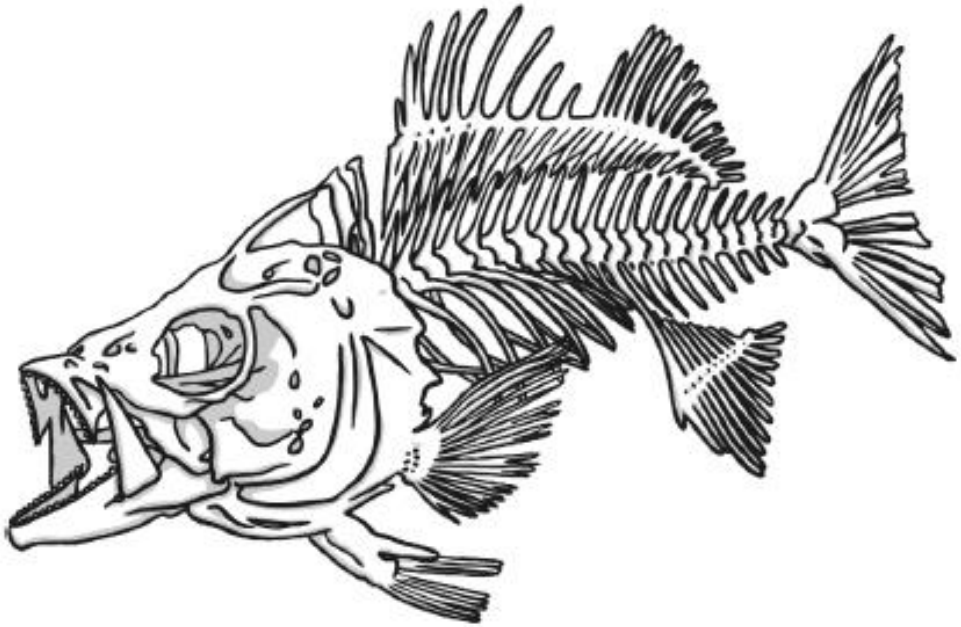

Label bones on the fish skeleton – how many can you remember and name?

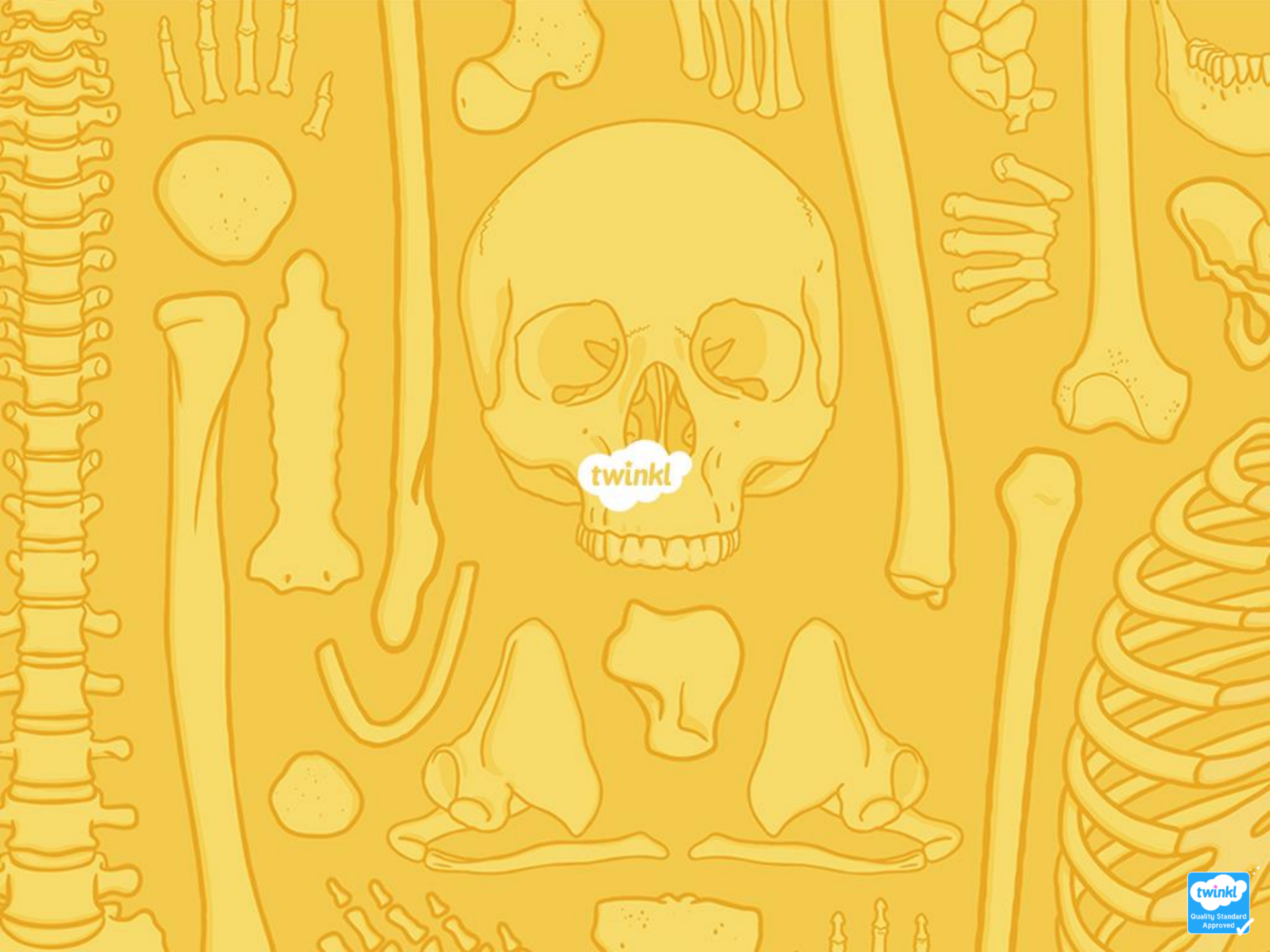

What bones look similar to those of a human? _____

Which bones look different to those of a human? _____

twinkl.co.uk

twinkl
Quality Standard
Approved